www.mymathscloud.com
My Maths Cloud

General Certificate of Education
January 2008
Advanced Subsidiary Examination

ASSESSMENT and QUALIFICATIONS ALLIANCE

**STATISTICS** **SS02**
**Unit Statistics 2**

Friday 11 January 2008 9.00 am to 10.30 am

**For this paper you must have:**
- an 8-page answer book
- the blue AQA booklet of formulae and statistical tables
- an insert for use in Questions 1 and 2 (enclosed).

You may use a graphics calculator.

Time allowed: 1 hour 30 minutes

**Instructions**
- Use blue or black ink or ball-point pen. Pencil should only be used for drawing.
- Write the information required on the front of your answer book. The *Examining Body* for this paper is AQA. The *Paper Reference* is SS02.
- Answer **all** questions.
- Show all necessary working; otherwise marks for method may be lost.
- The **final** answer to questions requiring the use of tables or calculators should normally be given to three significant figures.
- Fill in the boxes at the top of the insert.

**Information**
- The maximum mark for this paper is 75.
- The marks for questions are shown in brackets.

**Advice**
- Unless stated otherwise, you may quote formulae, without proof, from the booklet.

www.mymathscloud.com
My Maths Cloud

Answer **all** questions.

**1** [**Figure 1**, printed on the insert, is provided for use in this question.]

Emily works in an office. The box and whisker plot on **Figure 1** illustrates the number of minutes late that she arrived at the office on working days during 2006.

The following data are the number of minutes late that she arrived at the office for her 21 working days during January 2007. (Negative values indicate that she arrived early.)

15 37 22 8 23 44 16 22 46 2 −3 9 7 −5 4 −1 3 7 1 5 −2

(a) For these data:

the lower quartile is 1.5;
the median is 7;
the upper quartile is 22;
there are no outliers.

Add a box and whisker plot for Emily's 21 working days during January 2007 to **Figure 1**. *(3 marks)*

(b) Make three comments comparing Emily's punctuality during January 2007 with that during 2006. *(3 marks)*

(c) The data above, for Emily's number of minutes late during January 2007, are presented in date order. Identify one important feature which is not illustrated by the box and whisker plot. *(2 marks)*

www.mymathscloud.com
My Maths Cloud

**2** [**Figure 2**, printed on the insert, is provided for use in this question.]

Ted is a qualified karate instructor and decides to hold classes in a sports centre on Monday, Wednesday and Friday evenings.

The following table shows the attendance for the first four weeks of these classes.

| **Week** | **1** | | | **2** | | | **3** | | | **4** | | |
|---|---|---|---|---|---|---|---|---|---|---|---|---|
| **Day** | **Mon** | **Wed** | **Fri** | **Mon** | **Wed** | **Fri** | **Mon** | **Wed** | **Fri** | **Mon** | **Wed** | **Fri** |
| **Attendance** | 7 | 10 | 16 | 12 | 13 | 18 | 10 | 15 | 22 | 11 | 17 | 24 |

(a) Calculate values of a suitable moving average. *(3 marks)*

(b) Plot your moving average values on **Figure 2** and draw a trend line by eye. *(3 marks)*

(c) Use this trend line and your estimate of the 'Monday effect' to forecast the attendance on Monday of week 5. *(5 marks)*

(d) Ted decides that unless average attendance is at least 19 in week 6 he will stop holding classes.

State, with justification, whether you think it is likely that Ted will stop holding classes. *(2 marks)*

**Turn over for the next question**

www.mymathscloud.com
My Maths Cloud

**3** A bus to the city centre is scheduled to stop at Beech Road at 9.30 am on weekday mornings. The number of passengers getting on this bus at Beech Road may be modelled by a Poisson distribution with mean 8.5 .

(a) Find the probability that on a particular weekday morning the number of passengers getting on this bus at Beech Road is:

(i) 6 or fewer;

(ii) more than 9. *(4 marks)*

(b) The number of passengers getting **off** this bus at Beech Road on weekday mornings is independent of the number getting on and may be modelled by a Poisson distribution with mean 0.5 .

Find the probability that on a particular weekday morning:

(i) exactly 2 passengers will get off this bus at Beech Road;

(ii) this bus will not need to stop at Beech Road as no passenger wishes to get on or off. *(4 marks)*

(c) Serena, the bus driver, complains that the timetable does not allow her sufficient time to drive safely and to reach the city centre on schedule. The manager claims that there is enough time because it is unlikely that she will need to stop at every bus stop on the route.

**Without further calculation**, comment on the claim that she is unlikely to need to stop at every bus stop. Assume that, for each bus stop on the route, the probability of not needing to stop is similar to that at Beech Road. *(2 marks)*

**4** At the Berbekan Bakery a machine is used to measure out quantities of dough for making loaves. For each batch, the mean amount of dough per loaf is set using a control on the machine. The weights of the resulting loaves are normally distributed with standard deviation 24 grams.

The control is set to produce a batch of loaves with a mean weight of 1000 grams. The weights, in grams, of a random sample of nine loaves from this batch were

998 996 936 1002 957 968 920 943 1011

Using the 5% significance level, examine whether the mean weight of this batch of loaves is 1000 grams. *(8 marks)*

www.mymathscloud.com
My Maths Cloud

**5** A library has branches in Molcar and Garsden. The Molcar branch has 4 computer terminals available for the use of library members. Muttiah, a librarian, records the number of terminals, $X$, in use at random times during weekdays. He observes that $X$ may be modelled by the following probability distribution:

| $x$ | $P(X = x)$ |
|---|---|
| 0 | 0.005 |
| 1 | 0.015 |
| 2 | 0.080 |
| 3 | 0.150 |
| 4 | 0.750 |

(a) (i) Show that the mean of $X$ is $3.625$.

(ii) Find the standard deviation of $X$. *(5 marks)*

(b) Muttiah also records the number of computer terminals, $Y$, in use at random times during weekdays in the library at Garsden. He observes that $Y$ may be modelled by a Poisson distribution with mean $6.5$.

(i) Find the standard deviation of $Y$. *(2 marks)*

(ii) Give a reason why, although $Y$ may be adequately modelled by a Poisson distribution, it cannot follow a Poisson distribution exactly. *(1 mark)*

(iii) An extra terminal becomes available. Muttiah states that the mean number of computer terminals in use is smaller at Molcar than at Garsden and the standard deviation is also small. Hence he argues that there is little demand for an extra terminal at Molcar and therefore it should be installed at Garsden.

Comment on Muttiah's reasoning and on his conclusion. *(3 marks)*

**Turn over for the next question**

www.mymathscloud.com
My Maths Cloud

**6** The following table refers to the sale of dwellings in London and the South East of England from 1994 to 2004.

**Housing market: simple average house prices, mortgage advances and incomes of borrowers, by new/other dwellings, type of buyer and region**

| | | New dwellings | | | Other dwellings | | |
|---|---|---|---|---|---|---|---|
| | Percentage of mortgages to first time buyers | Average dwelling price £ | Average advance £ | Average recorded income of borrowers £ | Average dwelling price £ | Average advance £ | Average recorded income of borrowers £ |
| **London** | | | | | | | |
| 1994 | 61.7 | 75 200 | 56 054 | 24 960 | 87 563 | 63 775 | 29 278 |
| 1995 | 57.5 | 83 933 | 63 683 | 30 789 | 88 277 | 65 271 | 29 790 |
| 1996 | 50.4 | 99 292 | 71 189 | 32 232 | 93 321 | 68 667 | 31 308 |
| 1997 | 48.4 | 116 242 | 80 106 | 36 453 | 104 827 | 75 384 | 33 559 |
| 1998 | 55.9 | 125 079 | 91 041 | 38 734 | 114 166 | 81 023 | 35 193 |
| 1999 | 54.5 | 178 274 | 124 335 | 54 469 | 140 347 | 96 336 | 40 592 |
| 2000 | 51.0 | 210 655 | 139 193 | 57 532 | 161 145 | 109 963 | 43 538 |
| 2001 | 46.9 | 218 981 | 153 791 | 59 777 | 183 246 | 122 093 | 49 323 |
| 2002 | 38.6 | 239 360 | 162 777 | 61 710 | 205 120 | 137 359 | 52 360 |
| 2003 | 33.9 | 314 622 | 208 717 | 68 730 | 238 995 | 151 735 | 52 506 |
| 2004 | 35.2 | 310 613 | 217 970 | 73 495 | 268 686 | 172 801 | 55 315 |
| **South East** | | | | | | | |
| 1994 | 47.2 | 93 689 | 65 278 | 29 025 | 80 187 | 56 421 | 25 718 |
| 1995 | 44.0 | 105 474 | 73 733 | 34 242 | 79 340 | 57 083 | 25 756 |
| 1996 | 41.0 | 113 476 | 78 862 | 36 116 | 84 520 | 59 789 | 27 803 |
| 1997 | 37.9 | 121 488 | 83 388 | 37 301 | 91 782 | 64 993 | 29 587 |
| 1998 | 39.2 | 126 333 | 87 781 | 37 475 | 103 847 | 70 152 | 31 708 |
| 1999 | 38.0 | 165 225 | 105 988 | 45 442 | 117 575 | 78 147 | 34 274 |
| 2000 | 35.5 | 184 802 | 114 895 | 47 331 | 138 856 | 90 651 | 37 079 |
| 2001 | 33.6 | 196 079 | 126 583 | 51 887 | 154 733 | 96 651 | 40 758 |
| 2002 | 29.9 | 231 279 | 142 319 | 54 949 | 176 293 | 107 292 | 42 787 |
| 2003 | 23.0 | 276 318 | 169 893 | 58 613 | 212 517 | 126 376 | 45 583 |
| 2004 | 22.4 | 280 000 | 173 049 | 60 052 | 233 076 | 138 553 | 45 526 |

Source: *Housing Statistics*, Office of the Deputy Prime Minister, 2005

www.mymathscloud.com
My Maths Cloud

(a) For London during 1999, what percentage of mortgages were to first time buyers? *(1 mark)*

(b) For new dwellings:

(i) describe the trend in the average dwelling price in London from 1994 to 2004;

(ii) compare the average dwelling price from 1994 to 2004 in the South East with that in London. *(5 marks)*

(c) For London, calculate the ratio of the average advance to the average recorded income of borrowers for:

(i) new dwellings in 1994;

(ii) other dwellings in 1994;

(iii) new dwellings in 2004;

(iv) other dwellings in 2004.

Compare your ratios and briefly summarise your findings. *(4 marks)*

**7** Illustrate, by means of a sketch, a time series which exhibits:

(a) random variation about a downward linear trend;

(b) short-term variation about an upward linear trend. *(4 marks)*

**Turn over for the next question**

www.mymathscloud.com
My Maths Cloud

**8** A university employs 820 staff at a city centre site.

Natasha, an administrator in charge of car parking, wishes to survey members of staff as to their views on the present parking arrangements. A list of the 820 members of staff is available.

(a) Describe how Natasha could select a simple random sample of size 25 for the survey. *(4 marks)*

(b) The university has a car park with 200 parking spaces. The spaces are numbered from 1 to 200. There are 300 members of staff with permits to park in this car park and each morning the spaces are allocated on a first come, first served basis. Permit holders arriving when the car park is full have to park elsewhere. There are 220 members of staff on a waiting list for a permit and the remaining 300 members of staff do not wish to have a permit.

(i) It is suggested that, instead of a simple random sample, Natasha should take a stratified sample. Suggest two relevant factors that Natasha could use in the stratification of the staff. *(2 marks)*

(ii) A second suggestion is as follows:

Select a systematic sample of 25 parking spaces. Natasha and her assistant will wait in the car park in the morning and when a car parks in one of the selected spaces the driver will be given a questionnaire and asked to complete it.

(A) Describe how the systematic sample of 25 parking spaces could be selected.

(B) State one advantage of this method of obtaining completed questionnaires.

(C) State two sources of bias in this method of data collection. *(5 marks)*

**END OF QUESTIONS**

ACKNOWLEDGEMENT OF COPYRIGHT-HOLDERS AND PUBLISHERS

Crown copyright material is reproduced with the permission of the Controller of HMSO and the Queen's Printer for Scotland.

Copyright © 2008 AQA and its licensors. All rights reserved.

www.mymathscloud.com
My Maths Cloud

| Surname | | Other Names | |
|---|---|---|---|
| Centre Number | | Candidate Number | |
| Candidate Signature | | | |

General Certificate of Education
January 2008
Advanced Subsidiary Examination

ASSESSMENT and QUALIFICATIONS ALLIANCE

**STATISTICS** **SS02**
**Unit Statistics 2**

# Insert

Insert for use in **Questions 1 and 2**.

Fill in the boxes at the top of this page.

Fasten this insert securely to your answer book.

**Turn over for Figure 1**

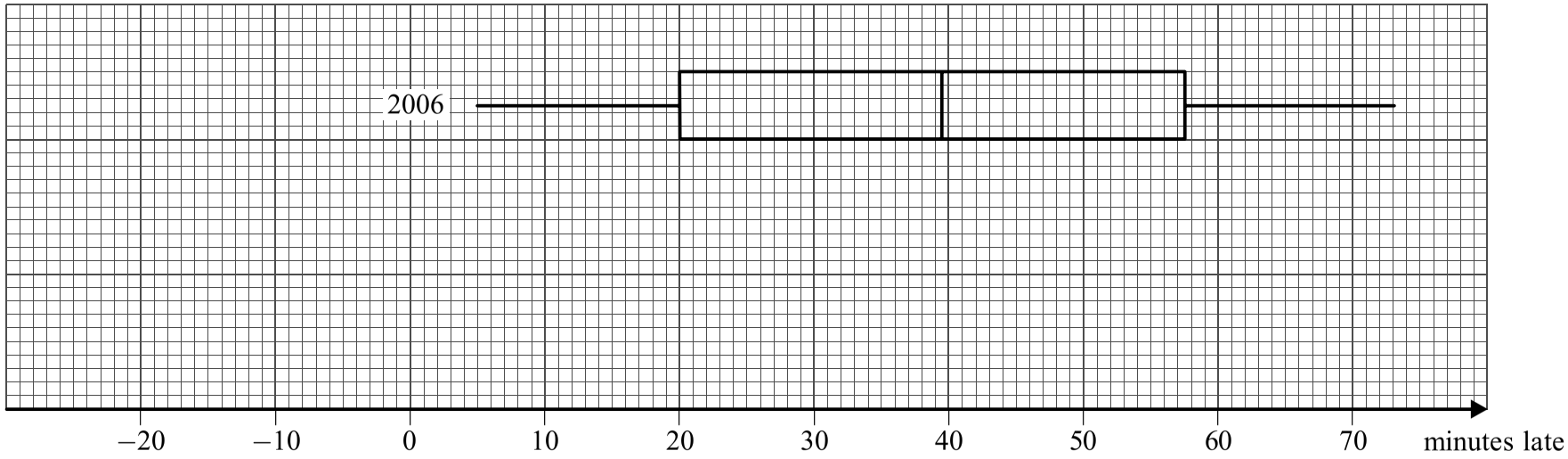

**Figure 1 (for use in Question 1)**

**Emily's Punctuality**

www.mymathscloud.com
My Maths Cloud

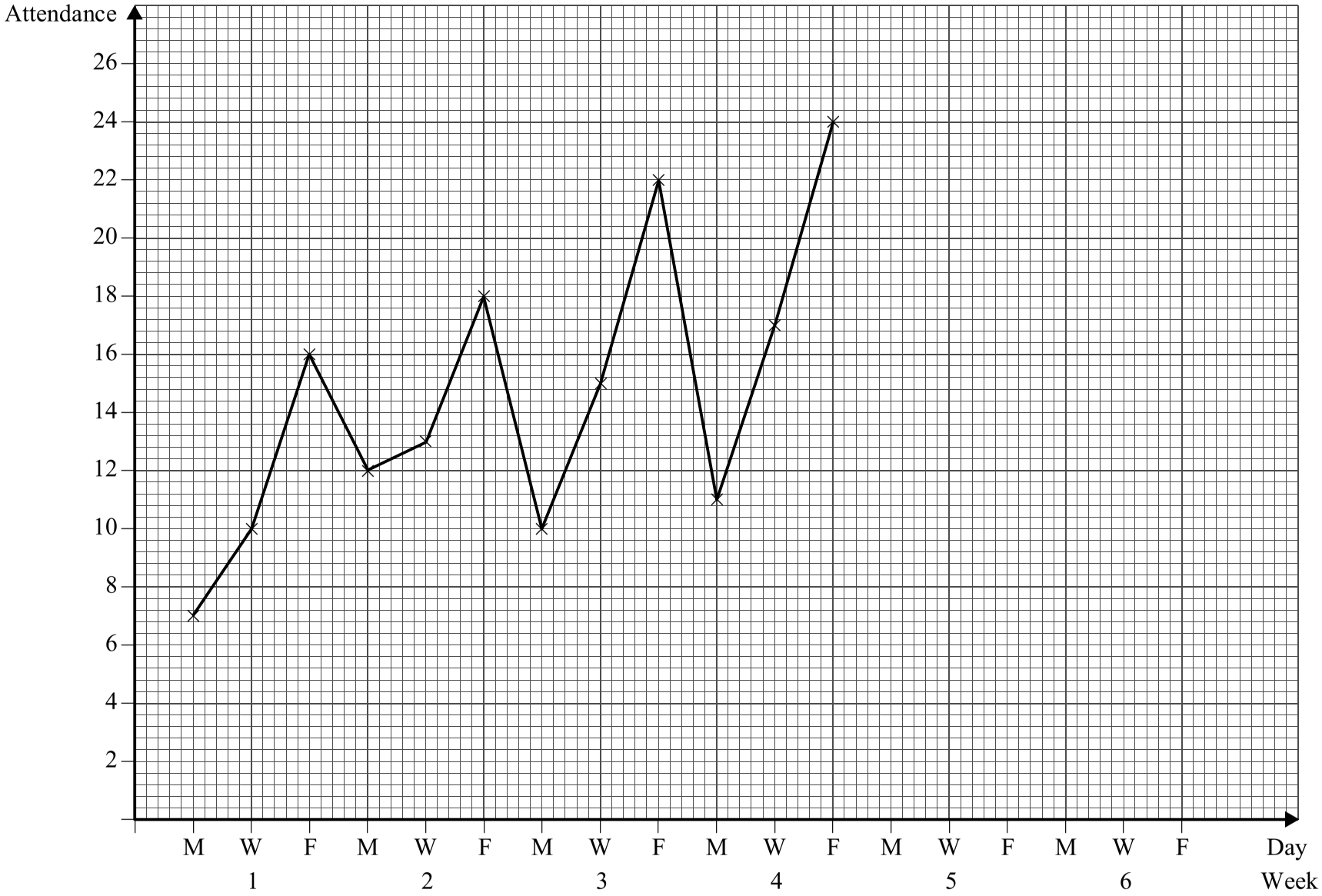

**Figure 2 (for use in Question 2)**

**Attendance at Karate Classes**

www.mymathscloud.com
My Maths Cloud

**There is no text printed on this page**

www.mymathscloud.com
My Maths Cloud

Copyright © 2008 AQA and its licensors. All rights reserved.